Creating Clocks Name:

Draw the hour and minute hand on the clock so it represents the time shown.

1) 8:10

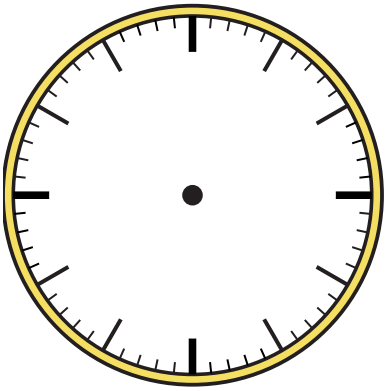

2) 3:00

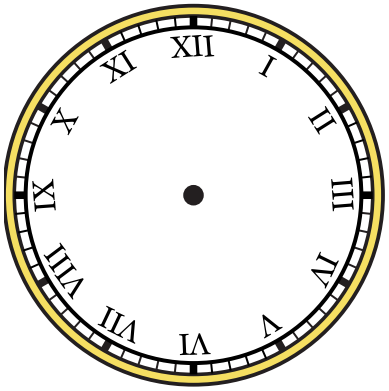

3) 3:35

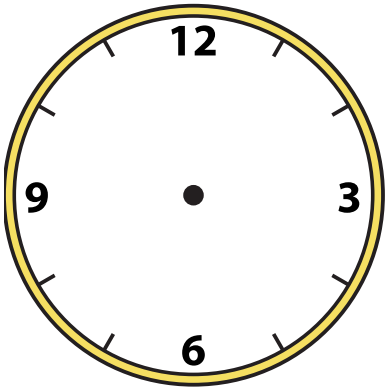

4)

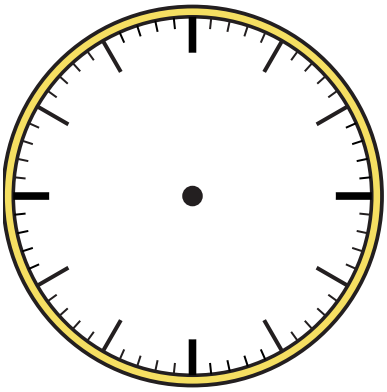

12:10

5)

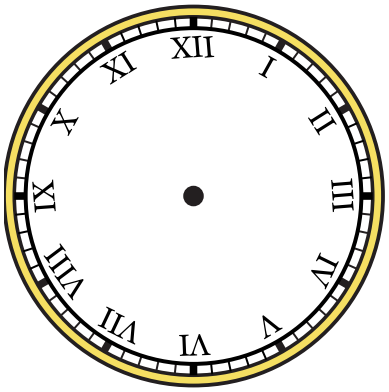

11:00

6) 4:35

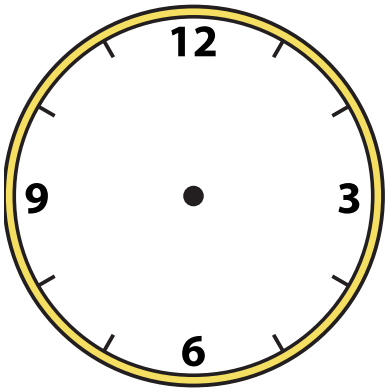

7) 5:35

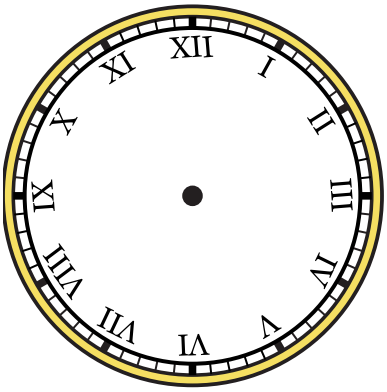

8) 1:10

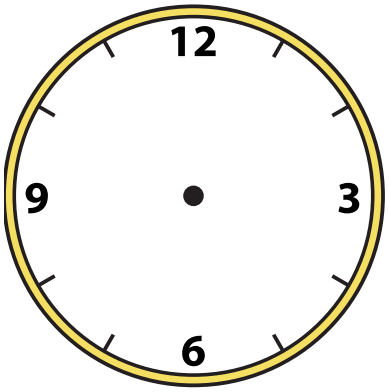

9) 7:35

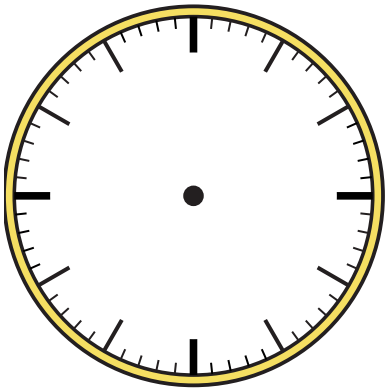

1-9	89	78	67	56	44	33	22	11	0

Creating Clocks Name: **Answer Key**

Draw the hour and minute hand on the clock so it represents the time shown.

1) 8:10

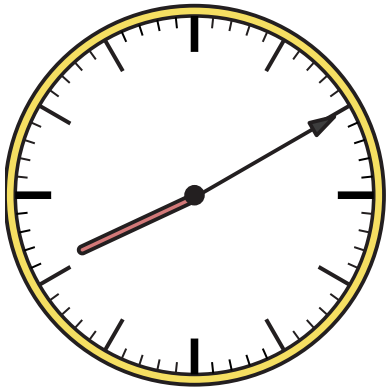

2) 3:00

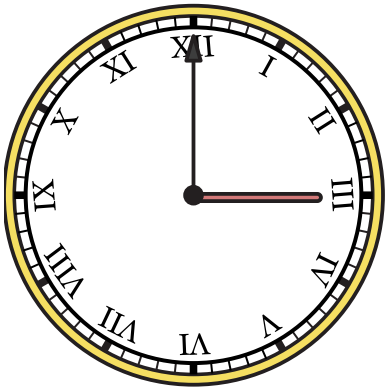

3) 3:35

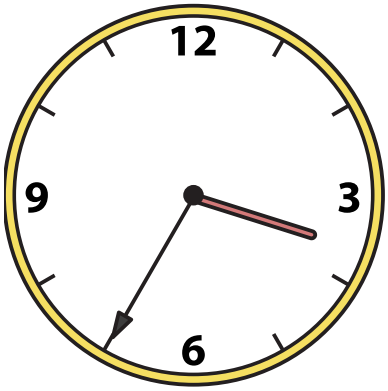

4)

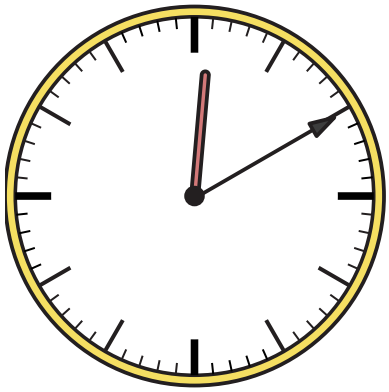

12:10

5)

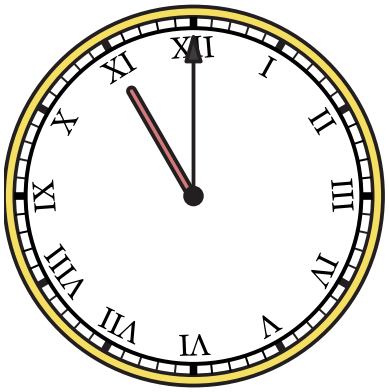

11:00

6) 4:35

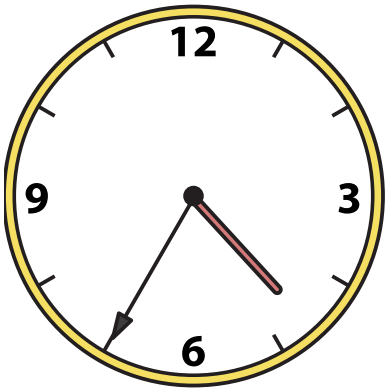

7) 5:35

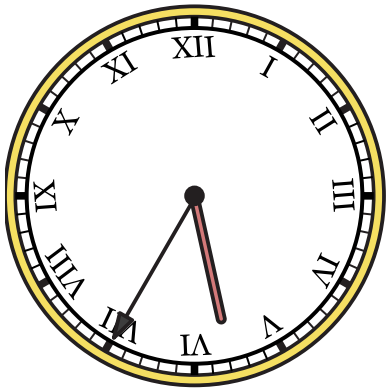

8) 1:10

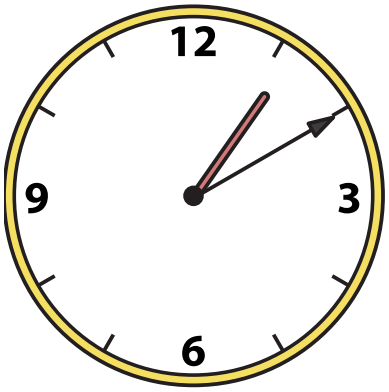

9) 7:35

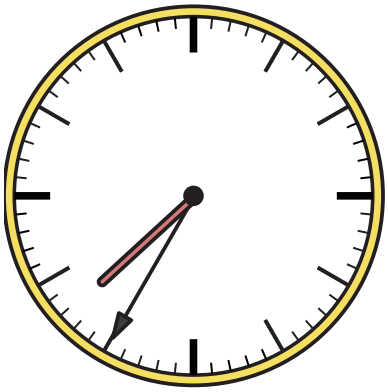