Creating Clocks Name:

Draw the hour and minute hand on the clock so it represents the time shown.

1) 3:45

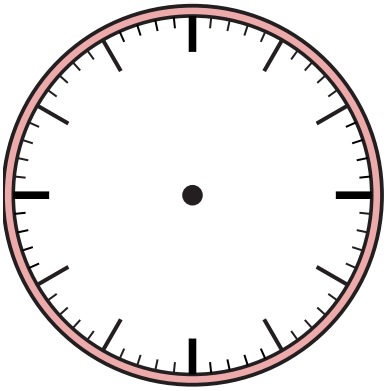

2) 3:13

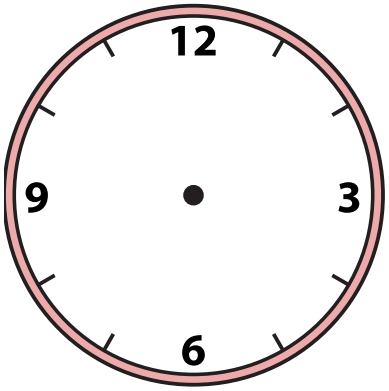

3) 4:41

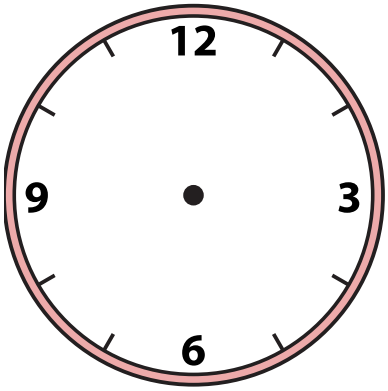

4) 8:34

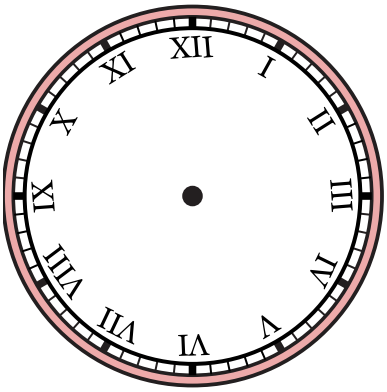

5) 1:47

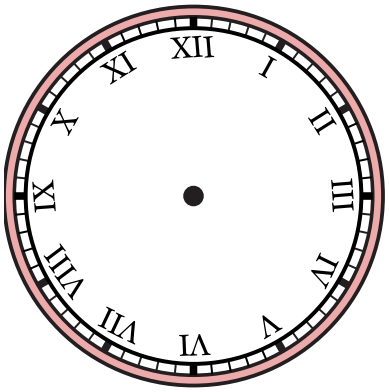

6) 9:20

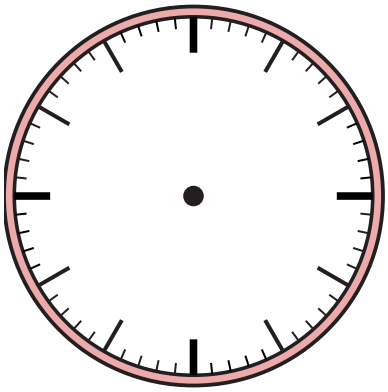

7) 7:22

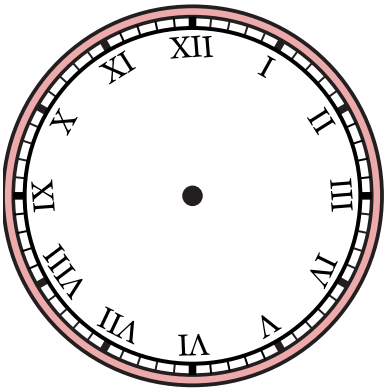

8) 4:56

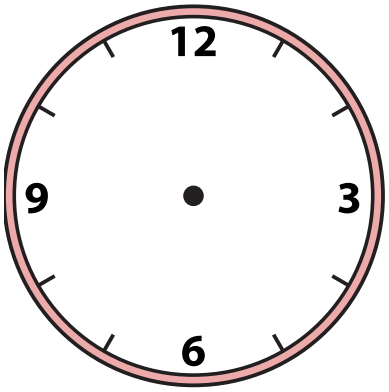

9) 5:13

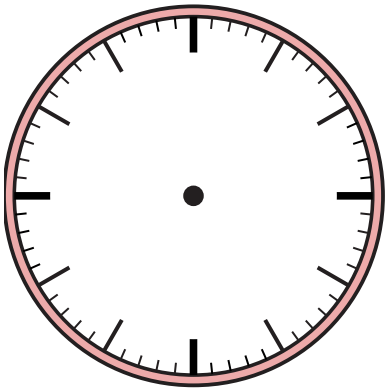

1-9	89	78	67	56	44	33	22	11	0

Creating Clocks Name: **Answer Key**

Draw the hour and minute hand on the clock so it represents the time shown.

1) 3:45

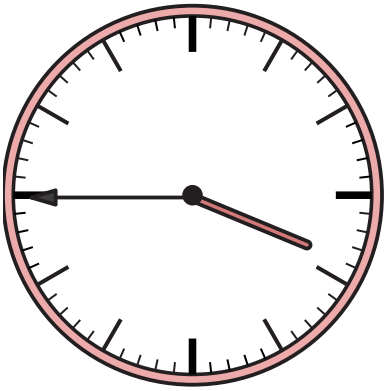

2) 3:13

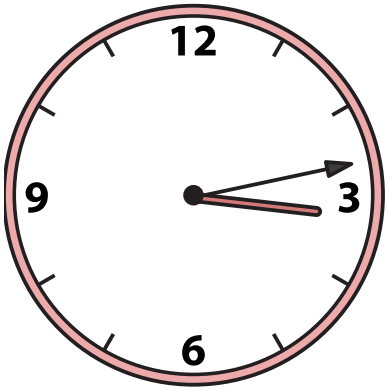

3) 4:41

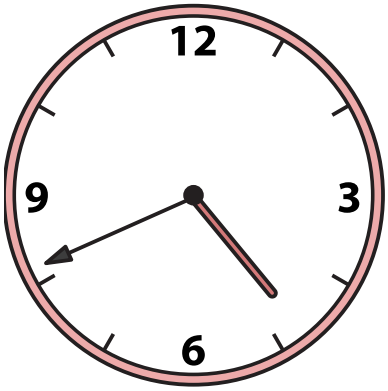

4) 8:34

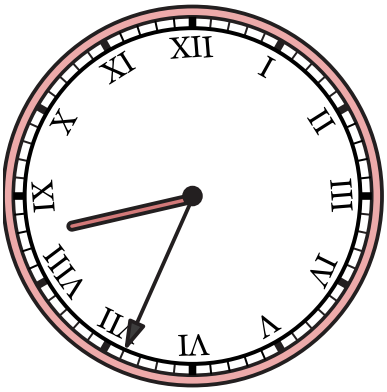

5) 1:47

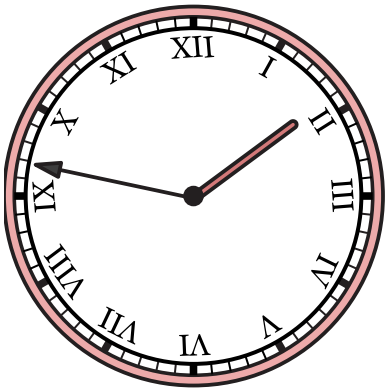

6) 9:20

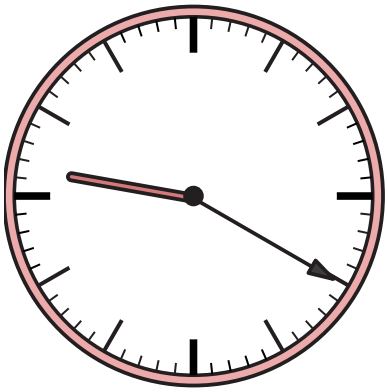

7) 7:22

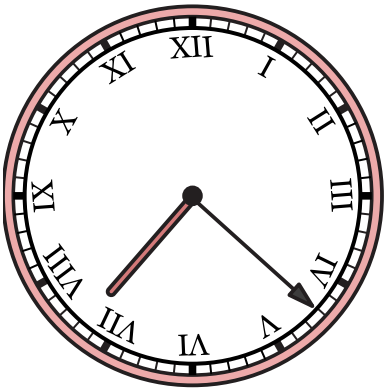

8) 4:56

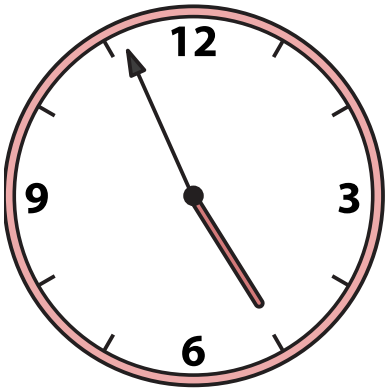

9) 5:13

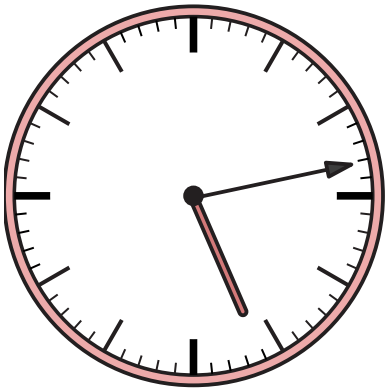

1-9	89	78	67	56	44	33	22	11	0