Creating Clocks Name:

Draw the hour and minute hand on the clock so it represents the time shown.

1) 3:31

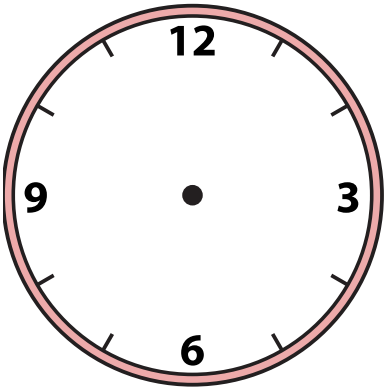

2) 5:45

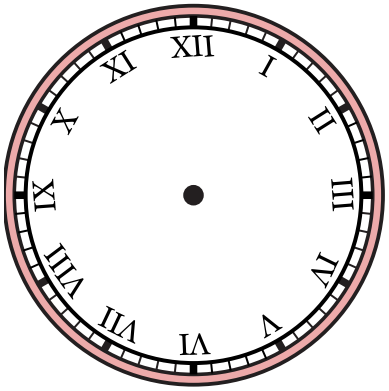

3) 3:29

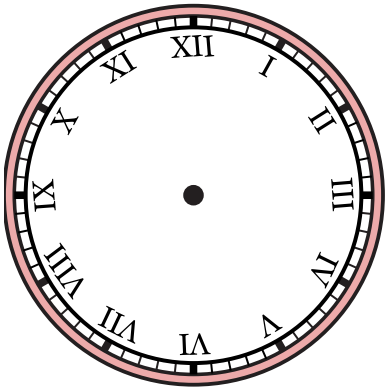

4) 5:48

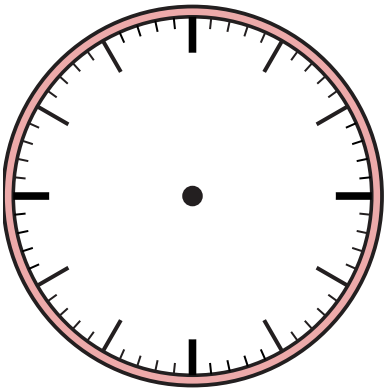

5)

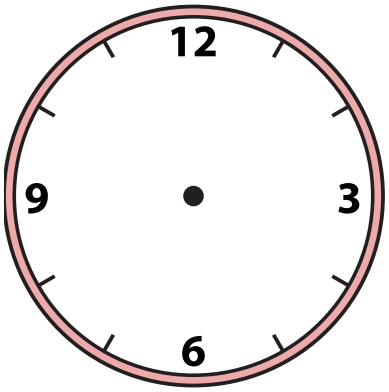

12:41

6) 4:38

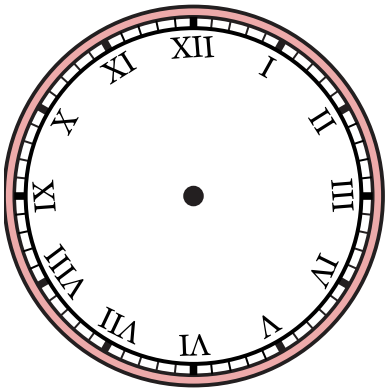

7) 5:22

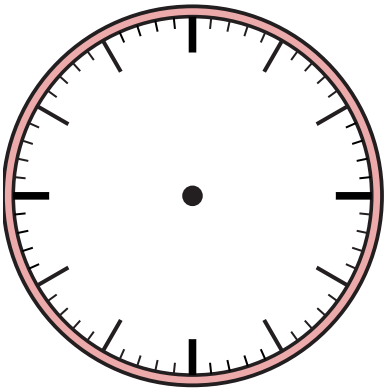

8)

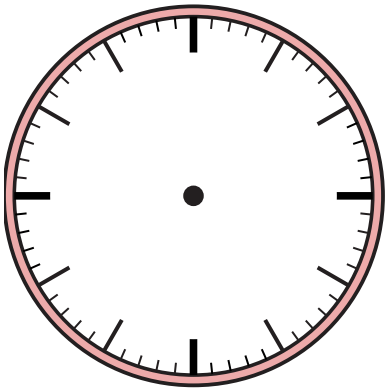

12:50

9) 6:55

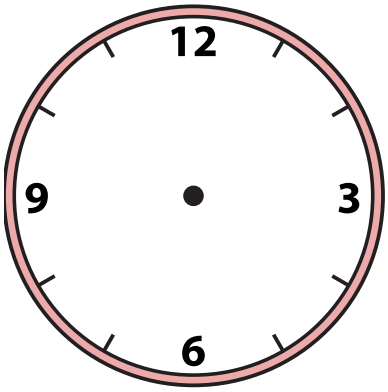

Creating Clocks Name: **Answer Key**

Draw the hour and minute hand on the clock so it represents the time shown.

1) 3:31

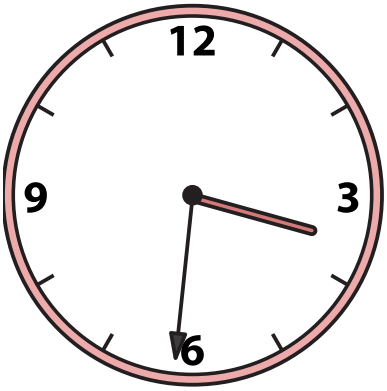

2) 5:45

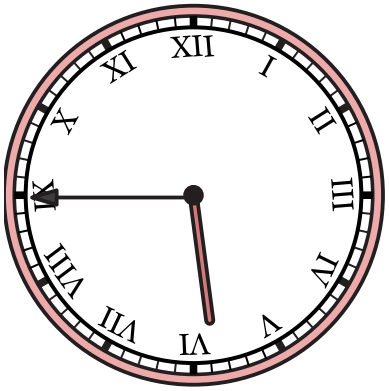

3) 3:29

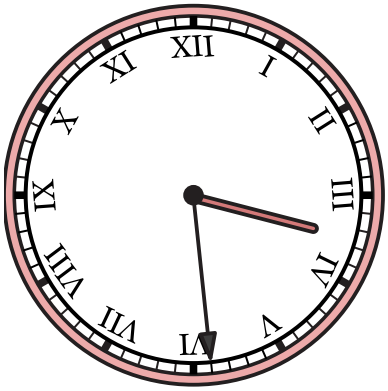

4) 5:48

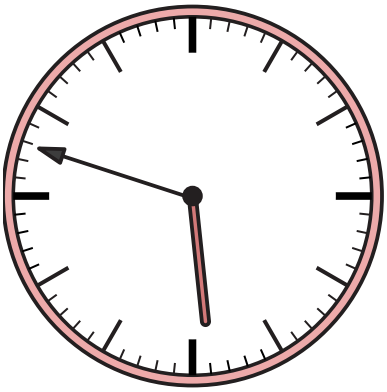

5)

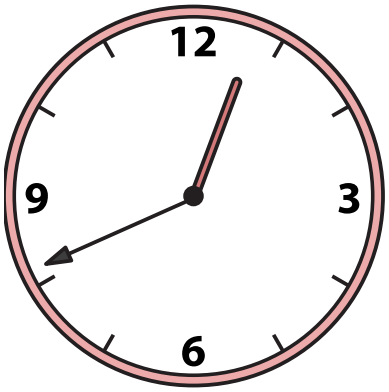

12:41

6) 4:38

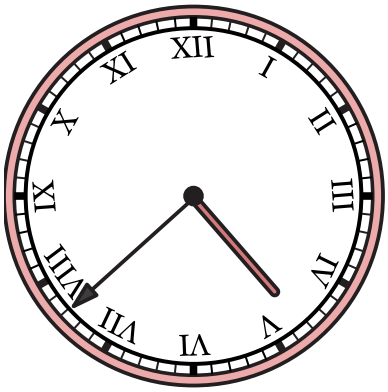

7) 5:22

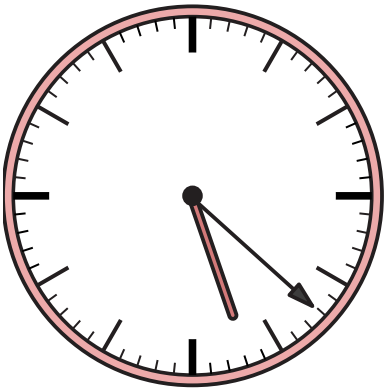

8)

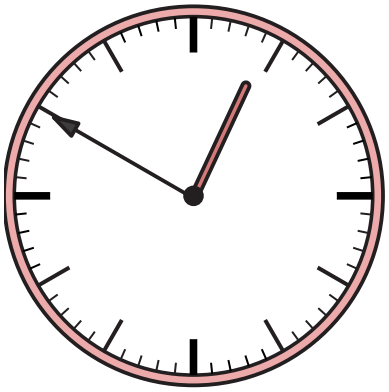

12:50

9) 6:55

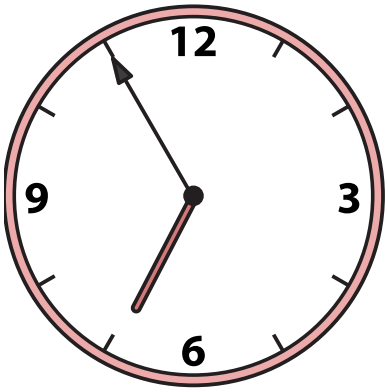