Creating Clocks

Name:

Draw the hour and minute hand on the clock so it represents the time shown.

1) 7:39

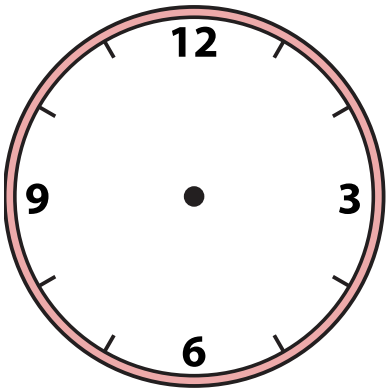

2) 9:01

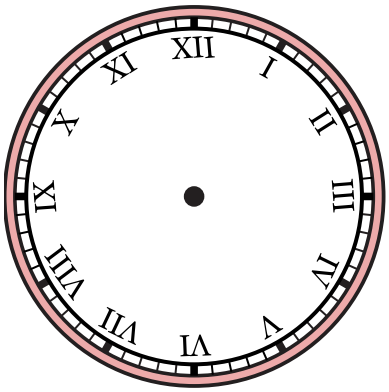

3) 7:06

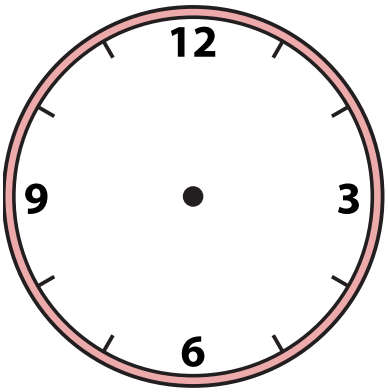

4) 5:50

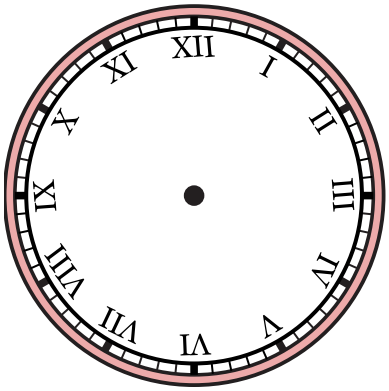

5) 3:34

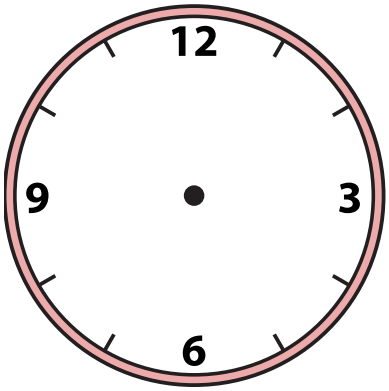

6) 7:02

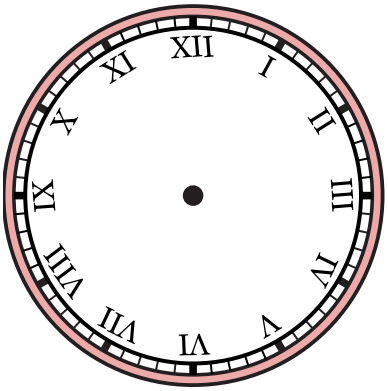

7)

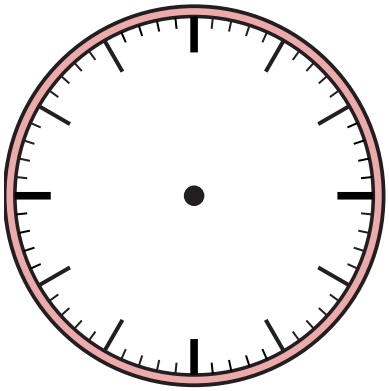

11:27

8)

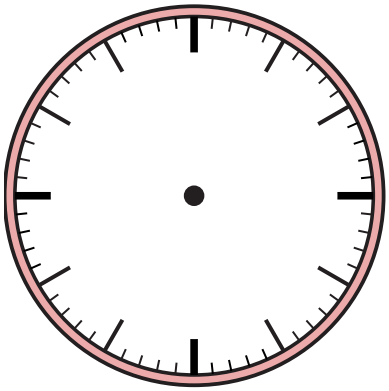

10:22

9)

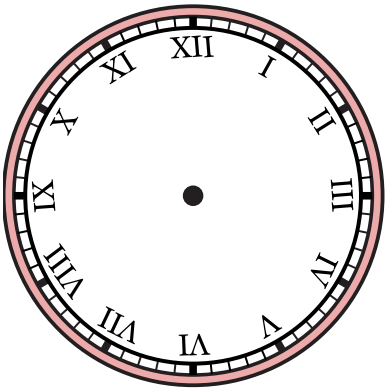

12:07

Creating Clocks

Name: **Answer Key**

Draw the hour and minute hand on the clock so it represents the time shown.

1) 7:39

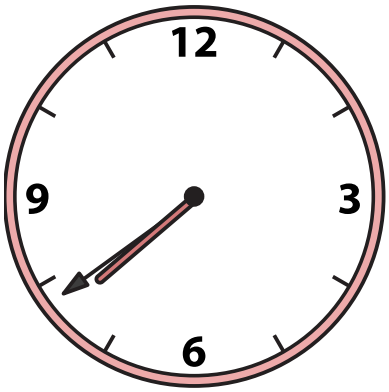

2) 9:01

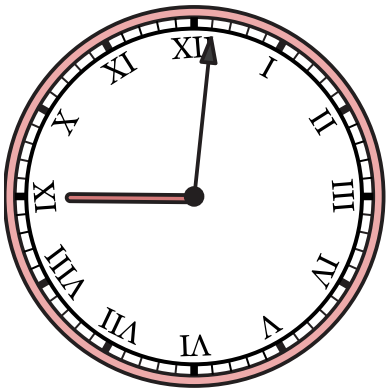

3) 7:06

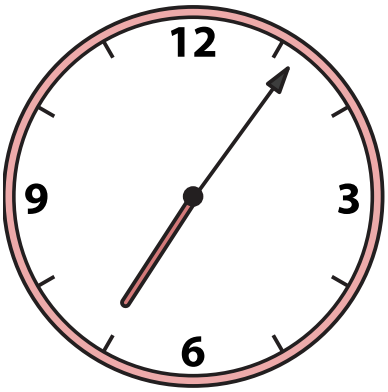

4) 5:50

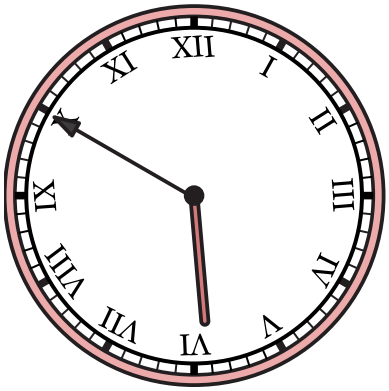

5) 3:34

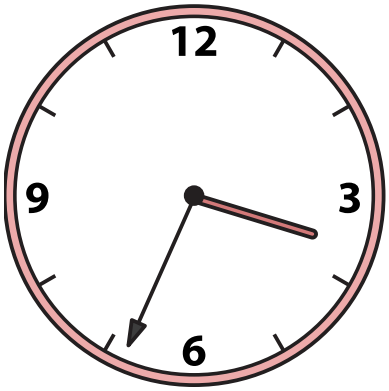

6) 7:02

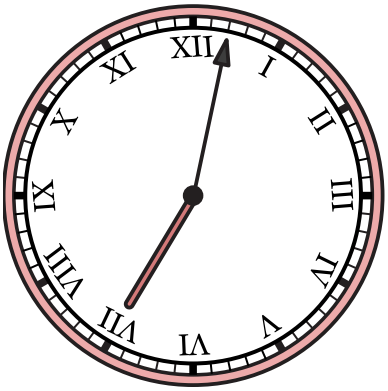

7)

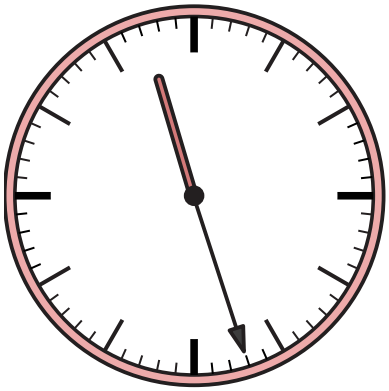

11:27

8)

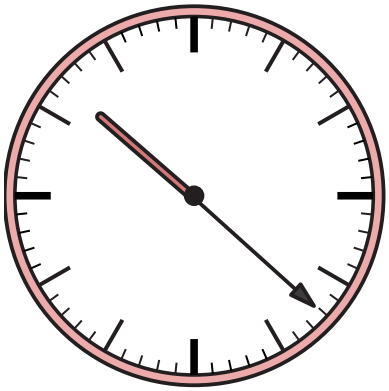

10:22

9)

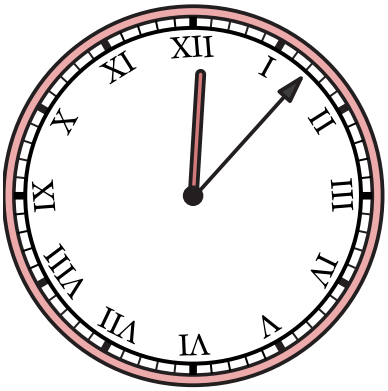

12:07