Creating Clocks Name:

Draw the hour and minute hand on the clock so it represents the time shown.

1)

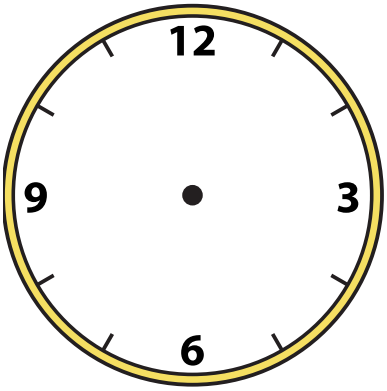

12:30

2)

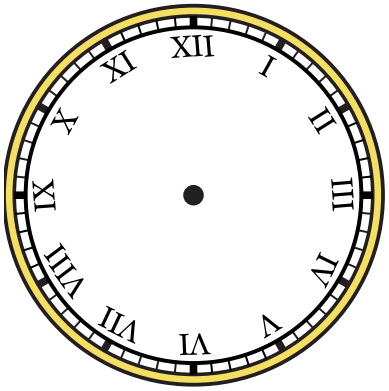

10:00

3) 6:00

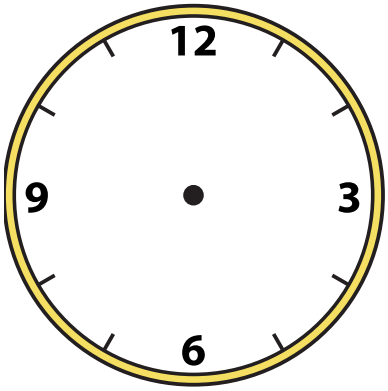

4) 1:00

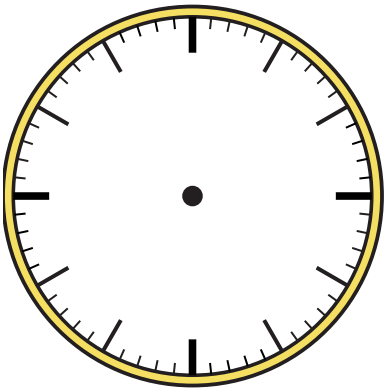

5) 8:45

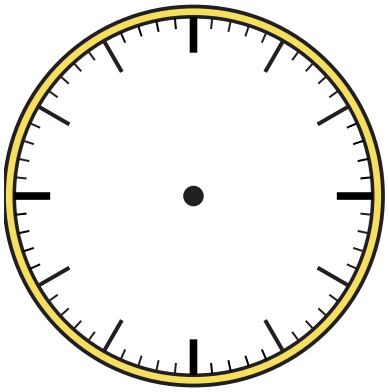

6) 1:30

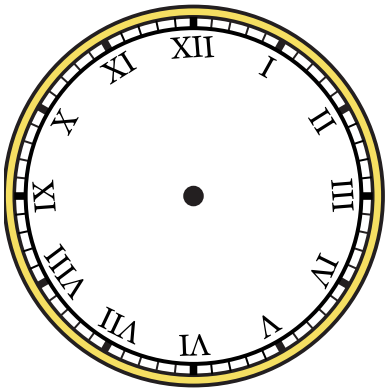

7) 8:15

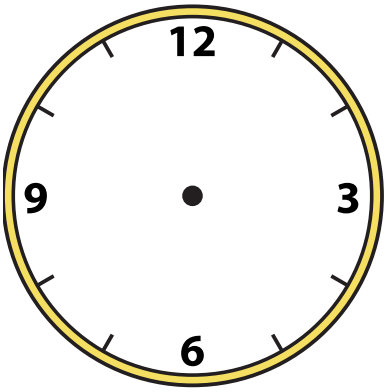

8)

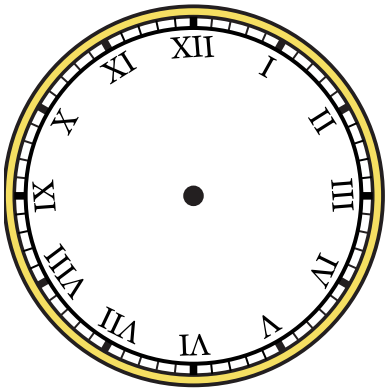

12:45

9)

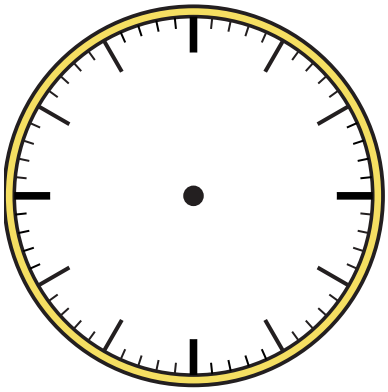

11:15

Creating Clocks

Name: **Answer Key**

Draw the hour and minute hand on the clock so it represents the time shown.

1)

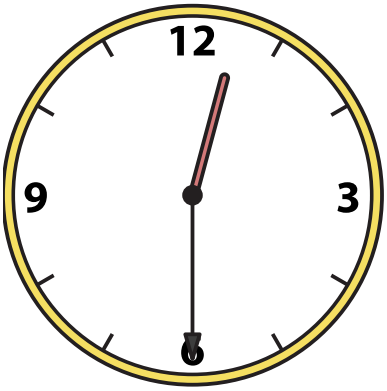

12:30

2)

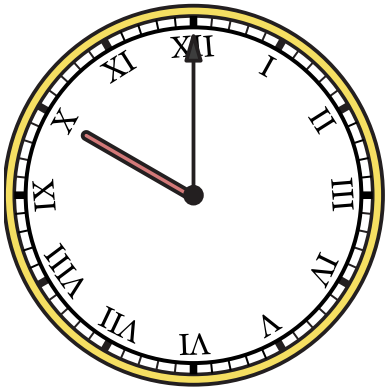

10:00

3) 6:00

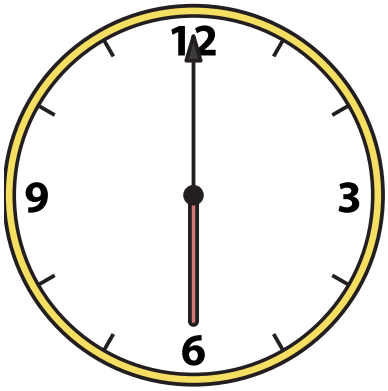

4) 1:00

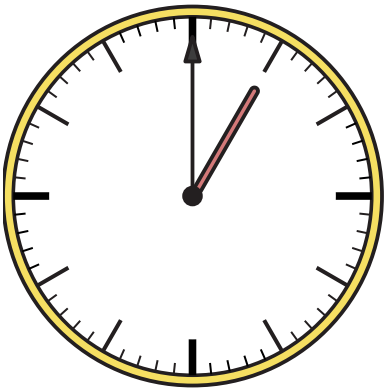

5) 8:45

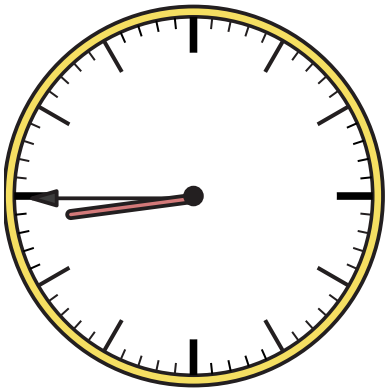

6) 1:30

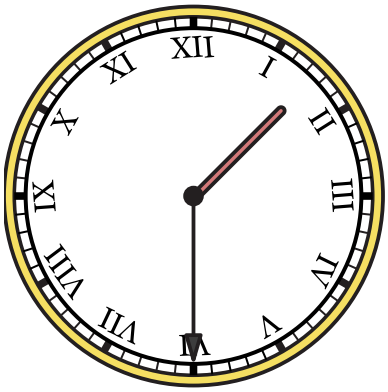

7) 8:15

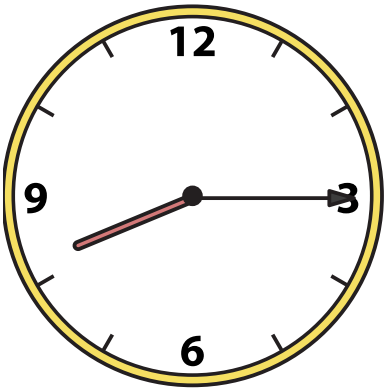

8)

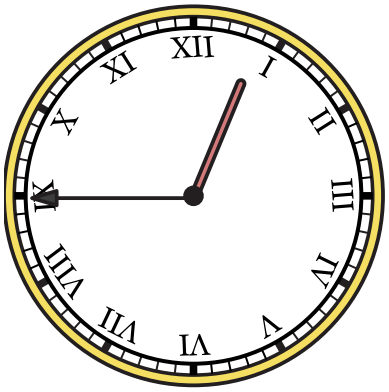

12:45

9)

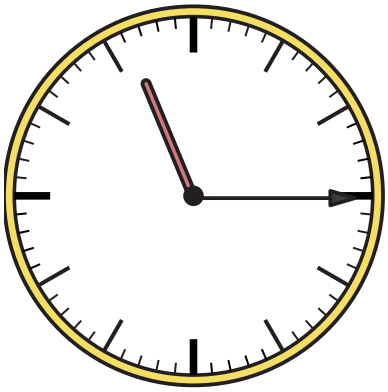

11:15