2 Digit Minus 2 Digit

Name:

Use subtraction to solve the following problems.

1) 78 - 21

2) 97 - 28

3) 51 - 22

4) 25 - 13

5) 82 - 51

6) 42 - 36

7) 98 - 68

8) 55 - 45

9) 59 - 54

10) 33 - 30

11) 34 - 23

12) 95 - 22

13) 58 - 34

14) 30 - 16

15) 74 - 15

16) 49 - 21

17) 77 - 35

18) 17 - 14

19) 18 - 14

20) 12 - 11

Answers

1. _____
2. _____
3. _____
4. _____
5. _____
6. _____
7. _____
8. _____
9. _____
10. _____
11. _____
12. _____
13. _____
14. _____
15. _____
16. _____
17. _____
18. _____
19. _____
20. _____

1-10	95	90	85	80	75	70	65	60	55	50
11-20	45	40	35	30	25	20	15	10	5	0

2 Digit Minus 2 Digit

Name: **Answer Key**

Use subtraction to solve the following problems.

1) 78 - 21 = 57

2) 97 - 28 = 69

3) 51 - 22 = 29

4) 25 - 13 = 12

5) 82 - 51 = 31

6) 42 - 36 = 6

7) 98 - 68 = 30

8) 55 - 45 = 10

9) 59 - 54 = 5

10) 33 - 30 = 3

11) 34 - 23 = 11

12) 95 - 22 = 73

13) 58 - 34 = 24

14) 30 - 16 = 14

15) 74 - 15 = 59

16) 49 - 21 = 28

17) 77 - 35 = 42

18) 17 - 14 = 3

19) 18 - 14 = 4

20) 12 - 11 = 1

Answers

1. **57**
2. **69**
3. **29**
4. **12**
5. **31**
6. **6**
7. **30**
8. **10**
9. **5**
10. **3**
11. **11**
12. **73**
13. **24**
14. **14**
15. **59**
16. **28**
17. **42**
18. **3**
19. **4**
20. **1**

1-10	95	90	85	80	75	70	65	60	55	50
11-20	45	40	35	30	25	20	15	10	5	0

2 Digit Minus 2 Digit

Name:

Use subtraction to solve the following problems.

30	31	6	10	5
12	24	29	59	3
57	14	73	69	11

1) 78 - 21

2) 97 - 28

3) 51 - 22

4) 25 - 13

5) 82 - 51

6) 42 - 36

7) 98 - 68

8) 55 - 45

9) 59 - 54

10) 33 - 30

11) 34 - 23

12) 95 - 22

13) 58 - 34

14) 30 - 16

15) 74 - 15

Answers

1. _____
2. _____
3. _____
4. _____
5. _____
6. _____
7. _____
8. _____
9. _____
10. _____
11. _____
12. _____
13. _____
14. _____
15. _____

1-10	93	87	80	73	67	60	53	47	40	33
11-15	27	20	13	7	0					

2 Digit Minus 2 Digit

Name:

Use subtraction to solve the following problems.

1) 36 - 19

2) 75 - 23

3) 77 - 65

4) 30 - 15

5) 44 - 24

6) 87 - 18

7) 80 - 77

8) 38 - 29

9) 78 - 40

10) 55 - 10

11) 67 - 52

12) 70 - 45

13) 48 - 20

14) 32 - 13

15) 99 - 88

16) 65 - 50

17) 34 - 16

18) 97 - 57

19) 70 - 30

20) 68 - 50

Answers

1. _____
2. _____
3. _____
4. _____
5. _____
6. _____
7. _____
8. _____
9. _____
10. _____
11. _____
12. _____
13. _____
14. _____
15. _____
16. _____
17. _____
18. _____
19. _____
20. _____

1-10	95	90	85	80	75	70	65	60	55	50
11-20	45	40	35	30	25	20	15	10	5	0

2 Digit Minus 2 Digit

Name: **Answer Key**

Use subtraction to solve the following problems.

1) 36 - 19 = 17

2) 75 - 23 = 52

3) 77 - 65 = 12

4) 30 - 15 = 15

5) 44 - 24 = 20

6) 87 - 18 = 69

7) 80 - 77 = 3

8) 38 - 29 = 9

9) 78 - 40 = 38

10) 55 - 10 = 45

11) 67 - 52 = 15

12) 70 - 45 = 25

13) 48 - 20 = 28

14) 32 - 13 = 19

15) 99 - 88 = 11

16) 65 - 50 = 15

17) 34 - 16 = 18

18) 97 - 57 = 40

19) 70 - 30 = 40

20) 68 - 50 = 18

Answers

1. 17
2. 52
3. 12
4. 15
5. 20
6. 69
7. 3
8. 9
9. 38
10. 45
11. 15
12. 25
13. 28
14. 19
15. 11
16. 15
17. 18
18. 40
19. 40
20. 18

1-10	95	90	85	80	75	70	65	60	55	50
11-20	45	40	35	30	25	20	15	10	5	0

2 Digit Minus 2 Digit

Name:

Use subtraction to solve the following problems.

20	12	15	69	3
19	17	11	25	45
15	52	38	28	9

1) 36 - 19

2) 75 - 23

3) 77 - 65

4) 30 - 15

5) 44 - 24

6) 87 - 18

7) 80 - 77

8) 38 - 29

9) 78 - 40

10) 55 - 10

11) 67 - 52

12) 70 - 45

13) 48 - 20

14) 32 - 13

15) 99 - 88

Answers

1. _____
2. _____
3. _____
4. _____
5. _____
6. _____
7. _____
8. _____
9. _____
10. _____
11. _____
12. _____
13. _____
14. _____
15. _____

1-10	93	87	80	73	67	60	53	47	40	33
11-15	27	20	13	7	0					

2 Digit Minus 2 Digit

Name:

Use subtraction to solve the following problems.

1) 21 - 11

2) 28 - 24

3) 62 - 55

4) 38 - 37

5) 59 - 11

6) 69 - 63

7) 78 - 20

8) 81 - 79

9) 86 - 39

10) 85 - 64

11) 90 - 54

12) 36 - 32

13) 39 - 24

14) 96 - 34

15) 38 - 13

16) 76 - 42

17) 59 - 57

18) 36 - 13

19) 99 - 83

20) 17 - 13

Answers

1. _____
2. _____
3. _____
4. _____
5. _____
6. _____
7. _____
8. _____
9. _____
10. _____
11. _____
12. _____
13. _____
14. _____
15. _____
16. _____
17. _____
18. _____
19. _____
20. _____

1-10	95	90	85	80	75	70	65	60	55	50
11-20	45	40	35	30	25	20	15	10	5	0

2 Digit Minus 2 Digit

Name: **Answer Key**

Use subtraction to solve the following problems.

1) 21 - 11 = 10

2) 28 - 24 = 4

3) 62 - 55 = 7

4) 38 - 37 = 1

5) 59 - 11 = 48

6) 69 - 63 = 6

7) 78 - 20 = 58

8) 81 - 79 = 2

9) 86 - 39 = 47

10) 85 - 64 = 21

11) 90 - 54 = 36

12) 36 - 32 = 4

13) 39 - 24 = 15

14) 96 - 34 = 62

15) 38 - 13 = 25

16) 76 - 42 = 34

17) 59 - 57 = 2

18) 36 - 13 = 23

19) 99 - 83 = 16

20) 17 - 13 = 4

Answers

1. 10
2. 4
3. 7
4. 1
5. 48
6. 6
7. 58
8. 2
9. 47
10. 21
11. 36
12. 4
13. 15
14. 62
15. 25
16. 34
17. 2
18. 23
19. 16
20. 4

1-10	95	90	85	80	75	70	65	60	55	50
11-20	45	40	35	30	25	20	15	10	5	0

2 Digit Minus 2 Digit

Name:

Use subtraction to solve the following problems.

4	58	15	10	62
25	47	7	2	21
1	48	36	6	4

1) 21 - 11 = _____

2) 28 - 24 = _____

3) 62 - 55 = _____

4) 38 - 37 = _____

5) 59 - 11 = _____

6) 69 - 63 = _____

7) 78 - 20 = _____

8) 81 - 79 = _____

9) 86 - 39 = _____

10) 85 - 64 = _____

11) 90 - 54 = _____

12) 36 - 32 = _____

13) 39 - 24 = _____

14) 96 - 34 = _____

15) 38 - 13 = _____

Answers

1. _____
2. _____
3. _____
4. _____
5. _____
6. _____
7. _____
8. _____
9. _____
10. _____
11. _____
12. _____
13. _____
14. _____
15. _____

1-10	93	87	80	73	67	60	53	47	40	33
11-15	27	20	13	7	0					

2 Digit Minus 2 Digit

Name:

Use subtraction to solve the following problems.

1) 89 - 10

2) 62 - 47

3) 44 - 42

4) 20 - 12

5) 31 - 11

6) 12 - 10

7) 45 - 12

8) 15 - 13

9) 12 - 11

10) 70 - 43

11) 86 - 29

12) 72 - 63

13) 61 - 16

14) 31 - 13

15) 35 - 10

16) 44 - 25

17) 11 - 10

18) 73 - 68

19) 28 - 17

20) 54 - 37

Answers

1. _____
2. _____
3. _____
4. _____
5. _____
6. _____
7. _____
8. _____
9. _____
10. _____
11. _____
12. _____
13. _____
14. _____
15. _____
16. _____
17. _____
18. _____
19. _____
20. _____

1-10	95	90	85	80	75	70	65	60	55	50
11-20	45	40	35	30	25	20	15	10	5	0

2 Digit Minus 2 Digit

Name: **Answer Key**

Use subtraction to solve the following problems.

1) 89 - 10 = 79

2) 62 - 47 = 15

3) 44 - 42 = 2

4) 20 - 12 = 8

5) 31 - 11 = 20

6) 12 - 10 = 2

7) 45 - 12 = 33

8) 15 - 13 = 2

9) 12 - 11 = 1

10) 70 - 43 = 27

11) 86 - 29 = 57

12) 72 - 63 = 9

13) 61 - 16 = 45

14) 31 - 13 = 18

15) 35 - 10 = 25

16) 44 - 25 = 19

17) 11 - 10 = 1

18) 73 - 68 = 5

19) 28 - 17 = 11

20) 54 - 37 = 17

Answers

1. 79
2. 15
3. 2
4. 8
5. 20
6. 2
7. 33
8. 2
9. 1
10. 27
11. 57
12. 9
13. 45
14. 18
15. 25
16. 19
17. 1
18. 5
19. 11
20. 17

1-10	95	90	85	80	75	70	65	60	55	50
11-20	45	40	35	30	25	20	15	10	5	0

2 Digit Minus 2 Digit

Name:

Use subtraction to solve the following problems.

45	25	9	1	18
57	2	33	2	2
15	27	8	20	79

1) 89 - 10

2) 62 - 47

3) 44 - 42

4) 20 - 12

5) 31 - 11

6) 12 - 10

7) 45 - 12

8) 15 - 13

9) 12 - 11

10) 70 - 43

11) 86 - 29

12) 72 - 63

13) 61 - 16

14) 31 - 13

15) 35 - 10

Answers

1. _____
2. _____
3. _____
4. _____
5. _____
6. _____
7. _____
8. _____
9. _____
10. _____
11. _____
12. _____
13. _____
14. _____
15. _____

1-10	93	87	80	73	67	60	53	47	40	33
11-15	27	20	13	7	0					

2 Digit Minus 2 Digit

Name:

Use subtraction to solve the following problems.

1) 19 - 15

2) 14 - 11

3) 62 - 39

4) 63 - 37

5) 20 - 14

6) 80 - 26

7) 90 - 40

8) 52 - 27

9) 98 - 17

10) 61 - 17

11) 86 - 55

12) 11 - 10

13) 42 - 34

14) 63 - 57

15) 58 - 41

16) 49 - 29

17) 83 - 78

18) 26 - 14

19) 74 - 71

20) 68 - 21

Answers

1. _____
2. _____
3. _____
4. _____
5. _____
6. _____
7. _____
8. _____
9. _____
10. _____
11. _____
12. _____
13. _____
14. _____
15. _____
16. _____
17. _____
18. _____
19. _____
20. _____

1-10	95	90	85	80	75	70	65	60	55	50
11-20	45	40	35	30	25	20	15	10	5	0

2 Digit Minus 2 Digit

Name: **Answer Key**

Use subtraction to solve the following problems.

1) 19 − 15 = 4

2) 14 − 11 = 3

3) 62 − 39 = 23

4) 63 − 37 = 26

5) 20 − 14 = 6

6) 80 − 26 = 54

7) 90 − 40 = 50

8) 52 − 27 = 25

9) 98 − 17 = 81

10) 61 − 17 = 44

11) 86 − 55 = 31

12) 11 − 10 = 1

13) 42 − 34 = 8

14) 63 − 57 = 6

15) 58 − 41 = 17

16) 49 − 29 = 20

17) 83 − 78 = 5

18) 26 − 14 = 12

19) 74 − 71 = 3

20) 68 − 21 = 47

Answers

1. 4
2. 3
3. 23
4. 26
5. 6
6. 54
7. 50
8. 25
9. 81
10. 44
11. 31
12. 1
13. 8
14. 6
15. 17
16. 20
17. 5
18. 12
19. 3
20. 47

1-10	95	90	85	80	75	70	65	60	55	50
11-20	45	40	35	30	25	20	15	10	5	0

2 Digit Minus 2 Digit

Name:

Use subtraction to solve the following problems.

23	31	26	81	44
6	54	50	25	17
3	1	6	4	8

1) 19 - 15

2) 14 - 11

3) 62 - 39

4) 63 - 37

5) 20 - 14

6) 80 - 26

7) 90 - 40

8) 52 - 27

9) 98 - 17

10) 61 - 17

11) 86 - 55

12) 11 - 10

13) 42 - 34

14) 63 - 57

15) 58 - 41

Answers

1. _____
2. _____
3. _____
4. _____
5. _____
6. _____
7. _____
8. _____
9. _____
10. _____
11. _____
12. _____
13. _____
14. _____
15. _____

1-10	93	87	80	73	67	60	53	47	40	33
11-15	27	20	13	7	0					

2 Digit Minus 2 Digit

Name:

Use subtraction to solve the following problems.

1) 16 - 14

2) 17 - 16

3) 73 - 55

4) 64 - 55

5) 91 - 34

6) 94 - 37

7) 94 - 51

8) 23 - 21

9) 97 - 41

10) 90 - 14

11) 21 - 16

12) 71 - 28

13) 15 - 12

14) 42 - 32

15) 53 - 12

16) 93 - 49

17) 67 - 60

18) 41 - 23

19) 58 - 39

20) 46 - 19

Answers

1. _____
2. _____
3. _____
4. _____
5. _____
6. _____
7. _____
8. _____
9. _____
10. _____
11. _____
12. _____
13. _____
14. _____
15. _____
16. _____
17. _____
18. _____
19. _____
20. _____

1-10	95	90	85	80	75	70	65	60	55	50
11-20	45	40	35	30	25	20	15	10	5	0

2 Digit Minus 2 Digit

Name: **Answer Key**

Use subtraction to solve the following problems.

1) 16 − 14 = 2

2) 17 − 16 = 1

3) 73 − 55 = 18

4) 64 − 55 = 9

5) 91 − 34 = 57

6) 94 − 37 = 57

7) 94 − 51 = 43

8) 23 − 21 = 2

9) 97 − 41 = 56

10) 90 − 14 = 76

11) 21 − 16 = 5

12) 71 − 28 = 43

13) 15 − 12 = 3

14) 42 − 32 = 10

15) 53 − 12 = 41

16) 93 − 49 = 44

17) 67 − 60 = 7

18) 41 − 23 = 18

19) 58 − 39 = 19

20) 46 − 19 = 27

Answers

1. 2
2. 1
3. 18
4. 9
5. 57
6. 57
7. 43
8. 2
9. 56
10. 76
11. 5
12. 43
13. 3
14. 10
15. 41
16. 44
17. 7
18. 18
19. 19
20. 27

1-10	95	90	85	80	75	70	65	60	55	50
11-20	45	40	35	30	25	20	15	10	5	0

2 Digit Minus 2 Digit

Name:

Use subtraction to solve the following problems.

3	2	5	43	43
57	18	56	10	57
41	2	9	1	76

1) 16 - 14

2) 17 - 16

3) 73 - 55

4) 64 - 55

5) 91 - 34

6) 94 - 37

7) 94 - 51

8) 23 - 21

9) 97 - 41

10) 90 - 14

11) 21 - 16

12) 71 - 28

13) 15 - 12

14) 42 - 32

15) 53 - 12

Answers

1. _____
2. _____
3. _____
4. _____
5. _____
6. _____
7. _____
8. _____
9. _____
10. _____
11. _____
12. _____
13. _____
14. _____
15. _____

1-10	93	87	80	73	67	60	53	47	40	33
11-15	27	20	13	7	0					

2 Digit Minus 2 Digit

Name:

Use subtraction to solve the following problems.

1) 70 - 14

2) 18 - 10

3) 49 - 19

4) 82 - 52

5) 44 - 38

6) 80 - 79

7) 44 - 14

8) 69 - 54

9) 91 - 71

10) 45 - 13

11) 50 - 25

12) 68 - 23

13) 47 - 17

14) 96 - 65

15) 80 - 32

16) 92 - 44

17) 60 - 31

18) 29 - 11

19) 96 - 16

20) 57 - 18

Answers

1. _____
2. _____
3. _____
4. _____
5. _____
6. _____
7. _____
8. _____
9. _____
10. _____
11. _____
12. _____
13. _____
14. _____
15. _____
16. _____
17. _____
18. _____
19. _____
20. _____

1-10	95	90	85	80	75	70	65	60	55	50
11-20	45	40	35	30	25	20	15	10	5	0

2 Digit Minus 2 Digit

Name: **Answer Key**

Use subtraction to solve the following problems.

1) 70 - 14 = 56

2) 18 - 10 = 8

3) 49 - 19 = 30

4) 82 - 52 = 30

5) 44 - 38 = 6

6) 80 - 79 = 1

7) 44 - 14 = 30

8) 69 - 54 = 15

9) 91 - 71 = 20

10) 45 - 13 = 32

11) 50 - 25 = 25

12) 68 - 23 = 45

13) 47 - 17 = 30

14) 96 - 65 = 31

15) 80 - 32 = 48

16) 92 - 44 = 48

17) 60 - 31 = 29

18) 29 - 11 = 18

19) 96 - 16 = 80

20) 57 - 18 = 39

Answers

1. 56
2. 8
3. 30
4. 30
5. 6
6. 1
7. 30
8. 15
9. 20
10. 32
11. 25
12. 45
13. 30
14. 31
15. 48
16. 48
17. 29
18. 18
19. 80
20. 39

1-10	95	90	85	80	75	70	65	60	55	50
11-20	45	40	35	30	25	20	15	10	5	0

2 Digit Minus 2 Digit

Name:

Use subtraction to solve the following problems.

45	31	30	48	30
25	15	8	32	30
20	1	56	30	6

1) 70 - 14

2) 18 - 10

3) 49 - 19

4) 82 - 52

5) 44 - 38

6) 80 - 79

7) 44 - 14

8) 69 - 54

9) 91 - 71

10) 45 - 13

11) 50 - 25

12) 68 - 23

13) 47 - 17

14) 96 - 65

15) 80 - 32

Answers

1. _____
2. _____
3. _____
4. _____
5. _____
6. _____
7. _____
8. _____
9. _____
10. _____
11. _____
12. _____
13. _____
14. _____
15. _____

1-10	93	87	80	73	67	60	53	47	40	33
11-15	27	20	13	7	0					

2 Digit Minus 2 Digit

Name:

Use subtraction to solve the following problems.

1) 28 - 18

2) 37 - 30

3) 11 - 10

4) 55 - 33

5) 85 - 54

6) 91 - 71

7) 31 - 15

8) 98 - 77

9) 91 - 71

10) 31 - 18

11) 83 - 63

12) 77 - 26

13) 67 - 60

14) 62 - 38

15) 49 - 14

16) 43 - 10

17) 67 - 30

18) 20 - 14

19) 21 - 15

20) 13 - 10

Answers

1. _____
2. _____
3. _____
4. _____
5. _____
6. _____
7. _____
8. _____
9. _____
10. _____
11. _____
12. _____
13. _____
14. _____
15. _____
16. _____
17. _____
18. _____
19. _____
20. _____

1-10	95	90	85	80	75	70	65	60	55	50
11-20	45	40	35	30	25	20	15	10	5	0

2 Digit Minus 2 Digit

Name: **Answer Key**

Use subtraction to solve the following problems.

1) 28 - 18 = 10

2) 37 - 30 = 7

3) 11 - 10 = 1

4) 55 - 33 = 22

5) 85 - 54 = 31

6) 91 - 71 = 20

7) 31 - 15 = 16

8) 98 - 77 = 21

9) 91 - 71 = 20

10) 31 - 18 = 13

11) 83 - 63 = 20

12) 77 - 26 = 51

13) 67 - 60 = 7

14) 62 - 38 = 24

15) 49 - 14 = 35

16) 43 - 10 = 33

17) 67 - 30 = 37

18) 20 - 14 = 6

19) 21 - 15 = 6

20) 13 - 10 = 3

Answers

1. 10
2. 7
3. 1
4. 22
5. 31
6. 20
7. 16
8. 21
9. 20
10. 13
11. 20
12. 51
13. 7
14. 24
15. 35
16. 33
17. 37
18. 6
19. 6
20. 3

1-10	95	90	85	80	75	70	65	60	55	50
11-20	45	40	35	30	25	20	15	10	5	0

2 Digit Minus 2 Digit

Name:

Use subtraction to solve the following problems.

31	35	20	1	51
13	21	7	20	10
22	24	16	7	20

1) 28 - 18

2) 37 - 30

3) 11 - 10

4) 55 - 33

5) 85 - 54

6) 91 - 71

7) 31 - 15

8) 98 - 77

9) 91 - 71

10) 31 - 18

11) 83 - 63

12) 77 - 26

13) 67 - 60

14) 62 - 38

15) 49 - 14

Answers

1. _____
2. _____
3. _____
4. _____
5. _____
6. _____
7. _____
8. _____
9. _____
10. _____
11. _____
12. _____
13. _____
14. _____
15. _____

1-10	93	87	80	73	67	60	53	47	40	33
11-15	27	20	13	7	0					

2 Digit Minus 2 Digit

Name:

Use subtraction to solve the following problems.

1) 54 - 27

2) 86 - 15

3) 55 - 51

4) 80 - 74

5) 36 - 21

6) 26 - 14

7) 87 - 35

8) 43 - 18

9) 15 - 13

10) 34 - 11

11) 93 - 28

12) 81 - 34

13) 68 - 61

14) 13 - 11

15) 39 - 22

16) 37 - 32

17) 36 - 22

18) 85 - 67

19) 49 - 22

20) 25 - 11

Answers

1. _____
2. _____
3. _____
4. _____
5. _____
6. _____
7. _____
8. _____
9. _____
10. _____
11. _____
12. _____
13. _____
14. _____
15. _____
16. _____
17. _____
18. _____
19. _____
20. _____

1-10	95	90	85	80	75	70	65	60	55	50
11-20	45	40	35	30	25	20	15	10	5	0

2 Digit Minus 2 Digit

Name: **Answer Key**

Use subtraction to solve the following problems.

1) 54 - 27 = 27

2) 86 - 15 = 71

3) 55 - 51 = 4

4) 80 - 74 = 6

5) 36 - 21 = 15

6) 26 - 14 = 12

7) 87 - 35 = 52

8) 43 - 18 = 25

9) 15 - 13 = 2

10) 34 - 11 = 23

11) 93 - 28 = 65

12) 81 - 34 = 47

13) 68 - 61 = 7

14) 13 - 11 = 2

15) 39 - 22 = 17

16) 37 - 32 = 5

17) 36 - 22 = 14

18) 85 - 67 = 18

19) 49 - 22 = 27

20) 25 - 11 = 14

Answers

1. 27
2. 71
3. 4
4. 6
5. 15
6. 12
7. 52
8. 25
9. 2
10. 23
11. 65
12. 47
13. 7
14. 2
15. 17
16. 5
17. 14
18. 18
19. 27
20. 14

1-10	95	90	85	80	75	70	65	60	55	50
11-20	45	40	35	30	25	20	15	10	5	0

2 Digit Minus 2 Digit

Name:

Use subtraction to solve the following problems.

27	17	15	2	65
52	12	2	23	71
6	4	7	25	47

1) 54 - 27

2) 86 - 15

3) 55 - 51

4) 80 - 74

5) 36 - 21

6) 26 - 14

7) 87 - 35

8) 43 - 18

9) 15 - 13

10) 34 - 11

11) 93 - 28

12) 81 - 34

13) 68 - 61

14) 13 - 11

15) 39 - 22

Answers

1. _____
2. _____
3. _____
4. _____
5. _____
6. _____
7. _____
8. _____
9. _____
10. _____
11. _____
12. _____
13. _____
14. _____
15. _____

1-10	93	87	80	73	67	60	53	47	40	33
11-15	27	20	13	7	0					

2 Digit Minus 2 Digit

Name:

Use subtraction to solve the following problems.

1) 32 - 19

2) 63 - 55

3) 15 - 10

4) 29 - 26

5) 92 - 29

6) 21 - 17

7) 51 - 11

8) 81 - 33

9) 88 - 66

10) 53 - 25

11) 77 - 25

12) 31 - 25

13) 87 - 19

14) 26 - 25

15) 90 - 37

16) 29 - 27

17) 31 - 28

18) 35 - 29

19) 99 - 13

20) 53 - 15

Answers

1. _____
2. _____
3. _____
4. _____
5. _____
6. _____
7. _____
8. _____
9. _____
10. _____
11. _____
12. _____
13. _____
14. _____
15. _____
16. _____
17. _____
18. _____
19. _____
20. _____

1-10	95	90	85	80	75	70	65	60	55	50
11-20	45	40	35	30	25	20	15	10	5	0

2 Digit Minus 2 Digit

Name: **Answer Key**

Use subtraction to solve the following problems.

1) 32 - 19 = 13

2) 63 - 55 = 8

3) 15 - 10 = 5

4) 29 - 26 = 3

5) 92 - 29 = 63

6) 21 - 17 = 4

7) 51 - 11 = 40

8) 81 - 33 = 48

9) 88 - 66 = 22

10) 53 - 25 = 28

11) 77 - 25 = 52

12) 31 - 25 = 6

13) 87 - 19 = 68

14) 26 - 25 = 1

15) 90 - 37 = 53

16) 29 - 27 = 2

17) 31 - 28 = 3

18) 35 - 29 = 6

19) 99 - 13 = 86

20) 53 - 15 = 38

Answers

1. 13
2. 8
3. 5
4. 3
5. 63
6. 4
7. 40
8. 48
9. 22
10. 28
11. 52
12. 6
13. 68
14. 1
15. 53
16. 2
17. 3
18. 6
19. 86
20. 38

1-10	95	90	85	80	75	70	65	60	55	50
11-20	45	40	35	30	25	20	15	10	5	0

2 Digit Minus 2 Digit

Name:

Use subtraction to solve the following problems.

5	8	40	53	22
1	6	68	28	3
52	13	48	63	4

1) 32 - 19

2) 63 - 55

3) 15 - 10

4) 29 - 26

5) 92 - 29

6) 21 - 17

7) 51 - 11

8) 81 - 33

9) 88 - 66

10) 53 - 25

11) 77 - 25

12) 31 - 25

13) 87 - 19

14) 26 - 25

15) 90 - 37

Answers

1. _____
2. _____
3. _____
4. _____
5. _____
6. _____
7. _____
8. _____
9. _____
10. _____
11. _____
12. _____
13. _____
14. _____
15. _____

1-10	93	87	80	73	67	60	53	47	40	33
11-15	27	20	13	7	0					