Finding Angle between Two Points

Name:

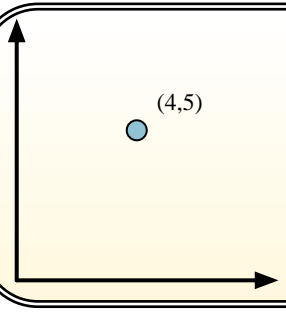

Calculate the angle of the circle relative to (0,0).

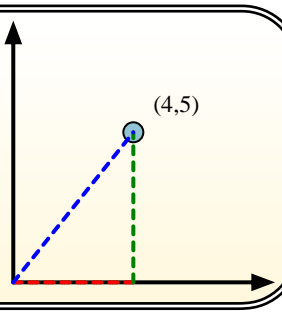

First find the slope.

$(y_2-y_1)\div(x_2-x_1) = m$

$(5-0)\div(4-0) = \mathbf{1.25}$

Then find the arc tangent (aka. inverse tangent) of the slope.

$\arctan(1.25) = \mathbf{51.34°}$

1)

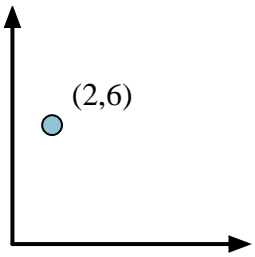

2)

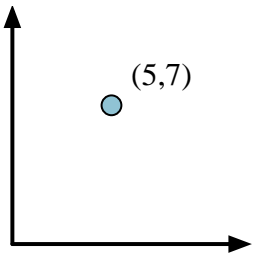

3)

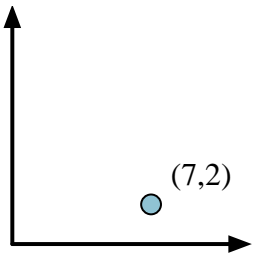

4)

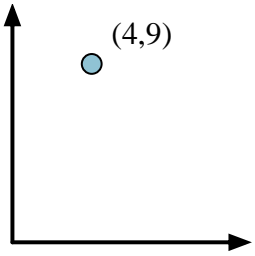

5)

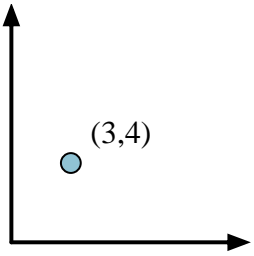

6)

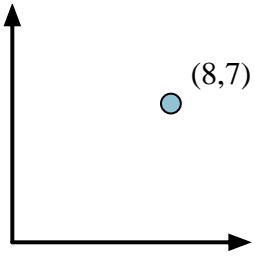

7)

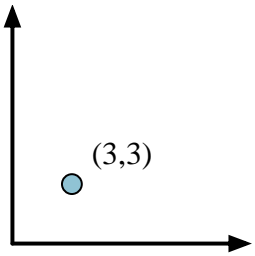

8)

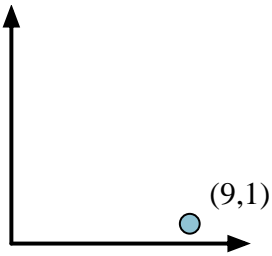

9)

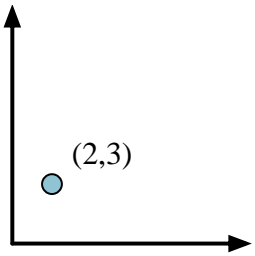

10)

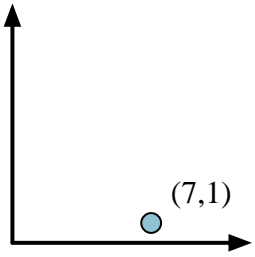

11)

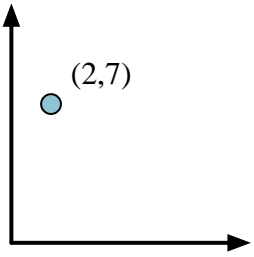

12)

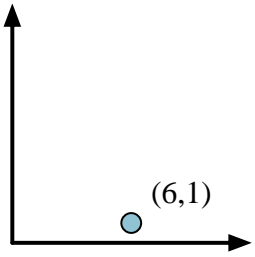

Answers

1. _____
2. _____
3. _____
4. _____
5. _____
6. _____
7. _____
8. _____
9. _____
10. _____
11. _____
12. _____

1-10	92	83	75	67	58	50	42	33	25	17
11-12	8	0								

Finding Angle between Two Points

Name: **Answer Key**

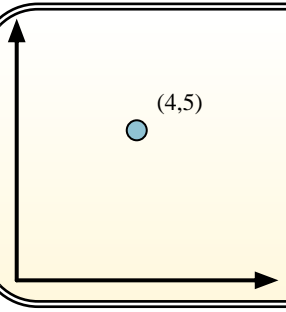

Calculate the angle of the circle relative to (0,0).

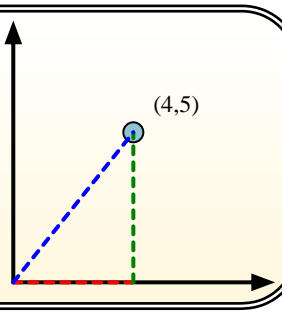

First find the slope.

$(y_2-y_1)\div(x_2-x_1) = m$

$(5-0)\div(4-0) =$ **1.25**

Then find the arc tangent (aka. inverse tangent) of the slope.

$\arctan(1.25) =$ **51.34°**

1)

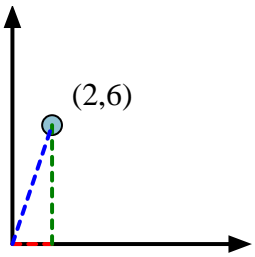

2)

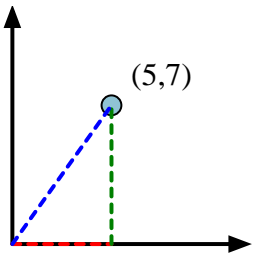

3)

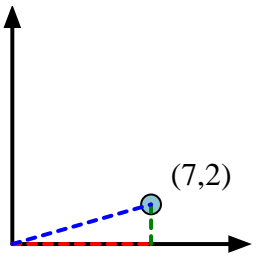

4)

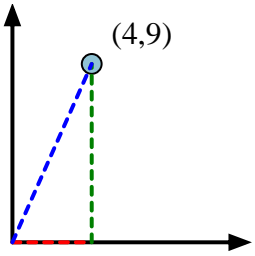

5)

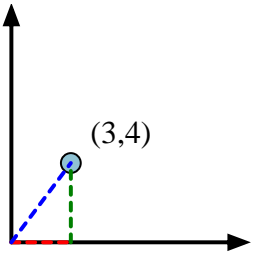

6)

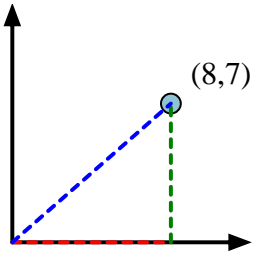

7)

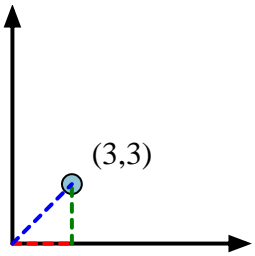

8)

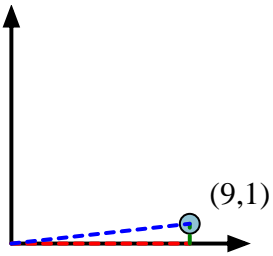

9)

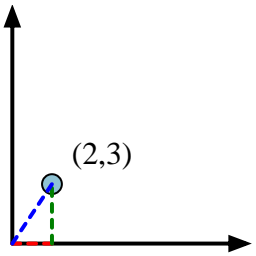

10)

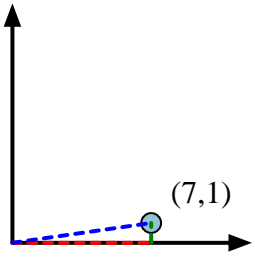

11)

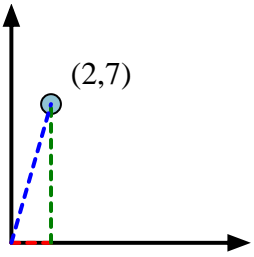

12)

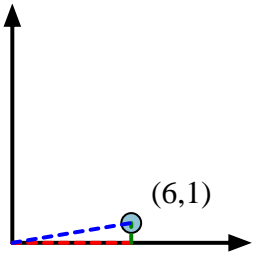

Answers

1. **71.57**
2. **54.46**
3. **15.95**
4. **66.04**
5. **53.13**
6. **41.19**
7. **45.00**
8. **6.34**
9. **56.31**
10. **8.13**
11. **74.05**
12. **9.46**

1-10	92	83	75	67	58	50	42	33	25	17
11-12	8	0								