Finding Missing Side Length of Right Triangle (Area)

Name:

Find the value of X.

1)

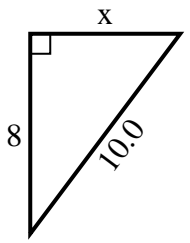

perimeter = 24 u

2)

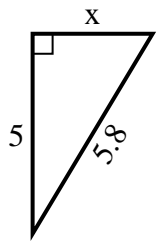

perimeter = 13.8 u

3)

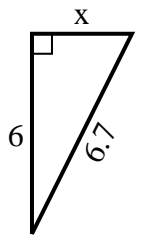

perimeter = 15.7 u

4)

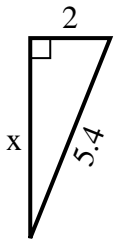

perimeter = 12.4 u

5)

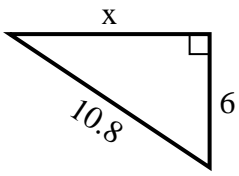

perimeter = 25.8 u

6)

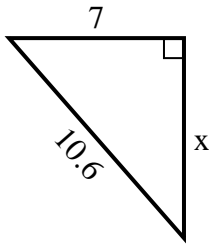

perimeter = 25.6 u

7)

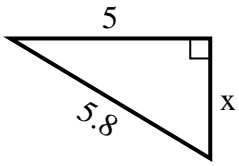

perimeter = 13.8 u

8)

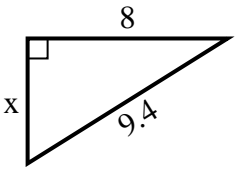

perimeter = 22.4 u

9)

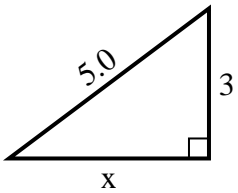

perimeter = 12 u

10)

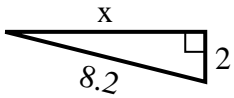

perimeter = 18.2 u

11)

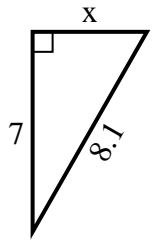

perimeter = 19.1 u

12)

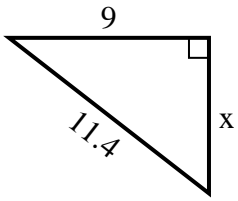

perimeter = 27.4 u

Answers

1. _____
2. _____
3. _____
4. _____
5. _____
6. _____
7. _____
8. _____
9. _____
10. _____
11. _____
12. _____

1-10	92	83	75	67	58	50	42	33	25	17
11-12	8	0								

Finding Missing Side Length of Right Triangle (Area) Name: **Answer Key**

Find the value of X.

1)

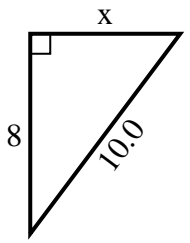

perimeter = 24 u

2)

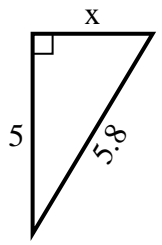

perimeter = 13.8 u

3)

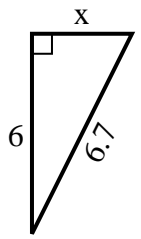

perimeter = 15.7 u

4)

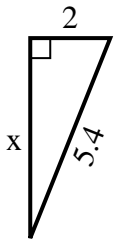

perimeter = 12.4 u

5)

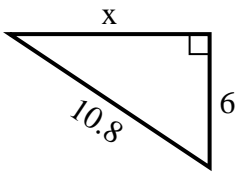

perimeter = 25.8 u

6)

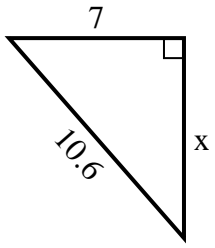

perimeter = 25.6 u

7)

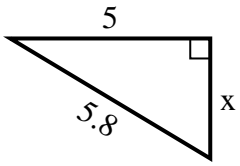

perimeter = 13.8 u

8)

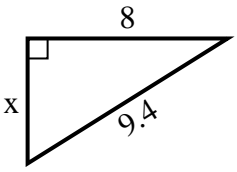

perimeter = 22.4 u

9)

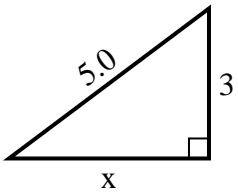

perimeter = 12 u

10)

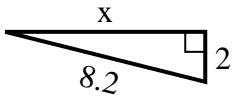

perimeter = 18.2 u

11)

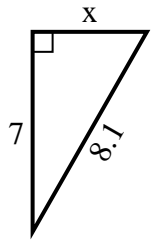

perimeter = 19.1 u

12)

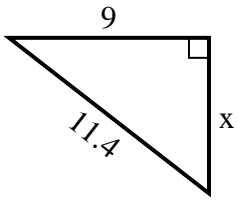

perimeter = 27.4 u

Answers

1. 6
2. 3
3. 3
4. 5
5. 9
6. 8
7. 3
8. 5
9. 4
10. 8
11. 4
12. 7

1-10	92	83	75	67	58	50	42	33	25	17
11-12	8	0								