Estimating Weight (Metric) Name:

Determine which letter best represents the weight.

Gram (g)

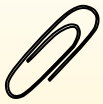

A gram is about the weight of a paperclip.

Kilogram (kg)

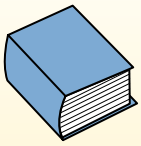

A kilogram is about the weight of a thick book.

Remember:
Kilo means 1,000. So a kilogram is 1,000 grams.
1 Kilogram is also about the same weight as 2 pounds.

1)

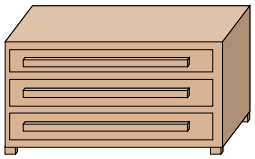

Dresser
A. 500 kilograms
B. 70 kilograms
C. 20 grams
D. 350 grams

2)

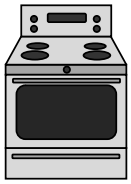

Stove
A. 70 kilograms
B. 15 grams
C. 70 grams
D. 15 kilograms

3)

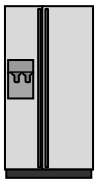

Refrigerator
A. 10 kilograms
B. 40 grams
C. 90 kilograms
D. 200 grams

4)

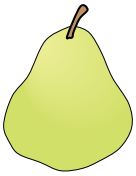

Pear
A. 170 kilograms
B. 2 kilograms
C. 170 grams
D. 2 grams

5)

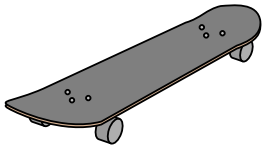

Skateboard
A. 20 grams
B. 200 grams
C. 2 kilograms
D. 15 kilograms

6)

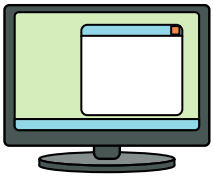

Monitor
A. 8 kilograms
B. 500 grams
C. 500 kilograms
D. 8 grams

7)

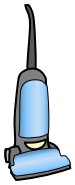

Vacuum
A. 20 kilograms
B. 90 grams
C. 500 kilograms
D. 50 grams

8)

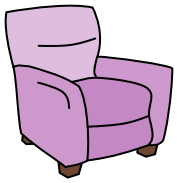

Recliner
A. 90 grams
B. 150 grams
C. 1 kilogram
D. 35 kilograms

9)

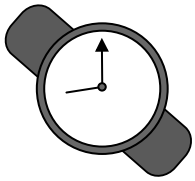

Wrist Watch
A. 500 kilograms
B. 1 kilogram
C. 1 gram
D. 90 grams

Answers

1. _____
2. _____
3. _____
4. _____
5. _____
6. _____
7. _____
8. _____
9. _____

1-9	89	78	67	56	44	33	22	11	0

Estimating Weight (Metric) Name: **Answer Key**

Determine which letter best represents the weight.

Gram (g)

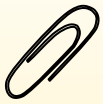

A gram is about the weight of a paperclip.

Kilogram (kg)

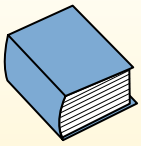

A kilogram is about the weight of a thick book.

Remember:
Kilo means 1,000. So a kilogram is 1,000 grams.
1 Kilogram is also about the same weight as 2 pounds.

1)

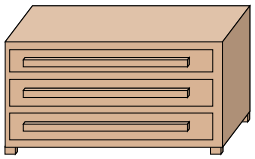

Dresser
A. 500 kilograms
B. 70 kilograms
C. 20 grams
D. 350 grams

2)

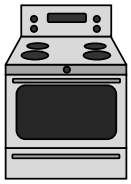

Stove
A. 70 kilograms
B. 15 grams
C. 70 grams
D. 15 kilograms

3)

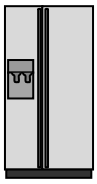

Refrigerator
A. 10 kilograms
B. 40 grams
C. 90 kilograms
D. 200 grams

4)

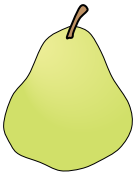

Pear
A. 170 kilograms
B. 2 kilograms
C. 170 grams
D. 2 grams

5)

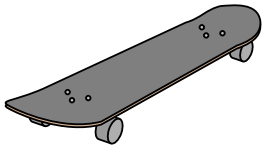

Skateboard
A. 20 grams
B. 200 grams
C. 2 kilograms
D. 15 kilograms

6)

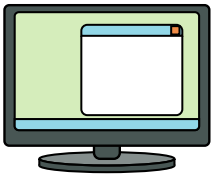

Monitor
A. 8 kilograms
B. 500 grams
C. 500 kilograms
D. 8 grams

7)

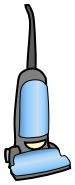

Vacuum
A. 20 kilograms
B. 90 grams
C. 500 kilograms
D. 50 grams

8)

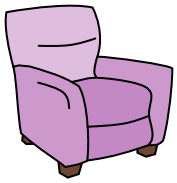

Recliner
A. 90 grams
B. 150 grams
C. 1 kilogram
D. 35 kilograms

9)

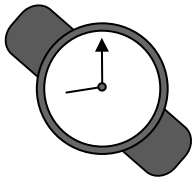

Wrist Watch
A. 500 kilograms
B. 1 kilogram
C. 1 gram
D. 90 grams

Answers

1. B
2. A
3. C
4. C
5. C
6. A
7. A
8. D
9. D

1-9	89	78	67	56	44	33	22	11	0